10 craies

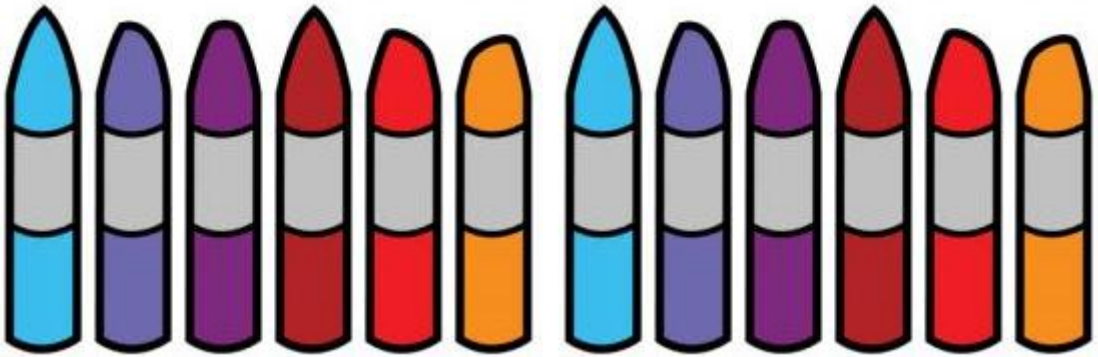

ou

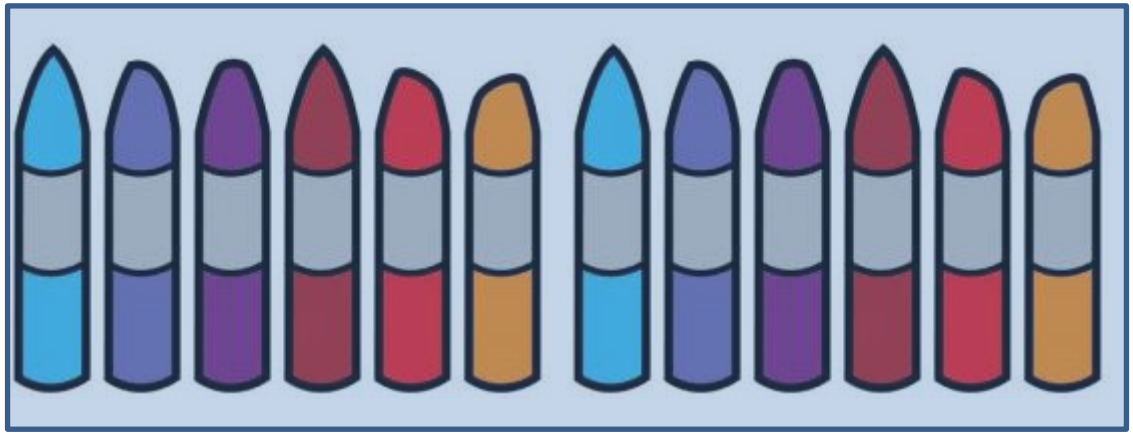

1 paquet de 10 craies

1 x 10

1 dizaine

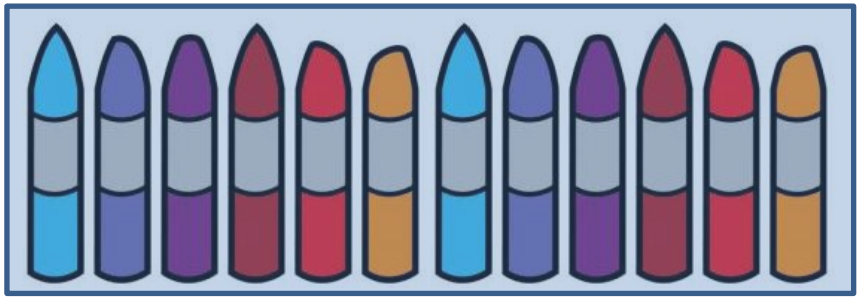

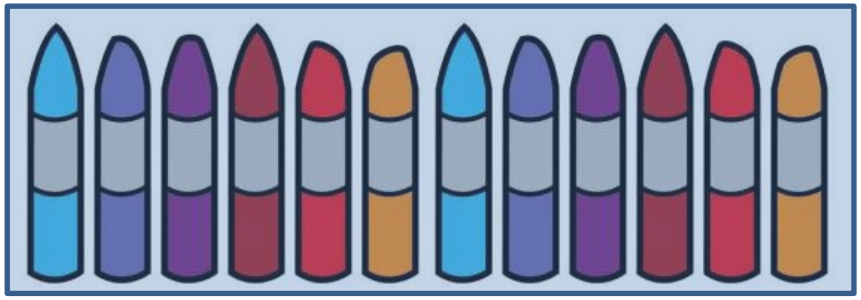

2 paquets de 10 craies

2 x 10

2 dizaines

= 20

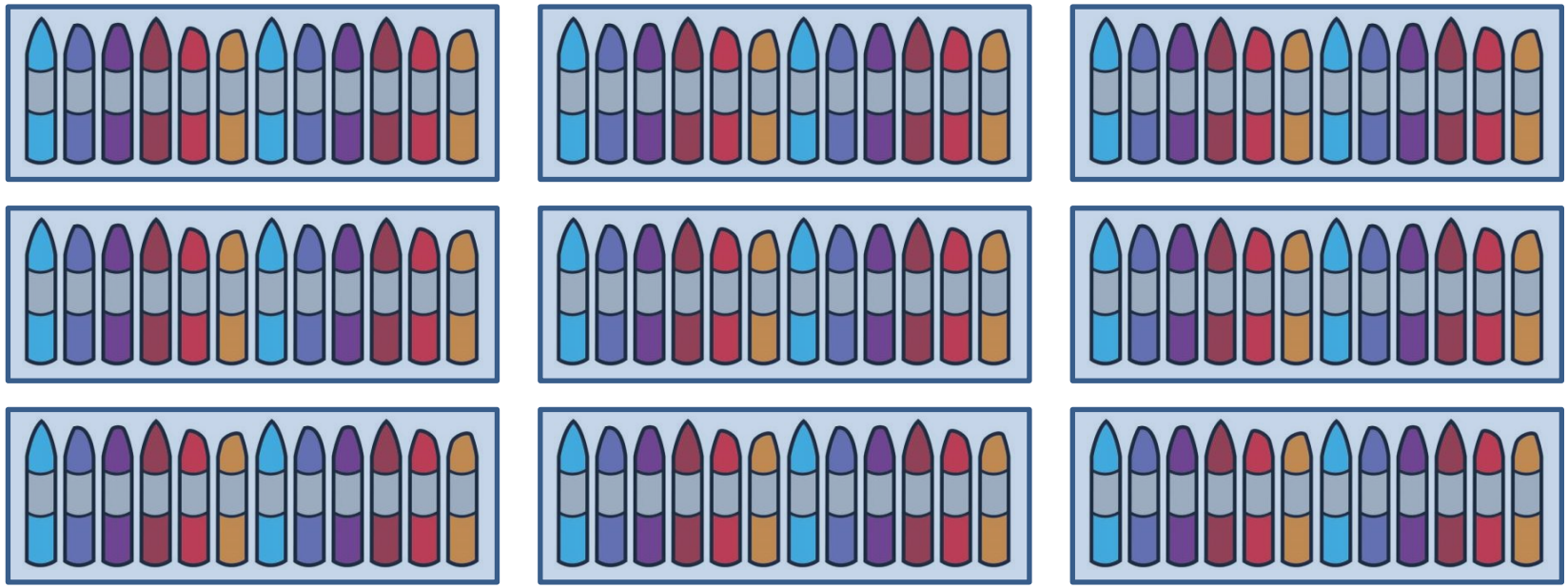

9 paquets de 10 craies

9 x 10

9 dizaines

= 90

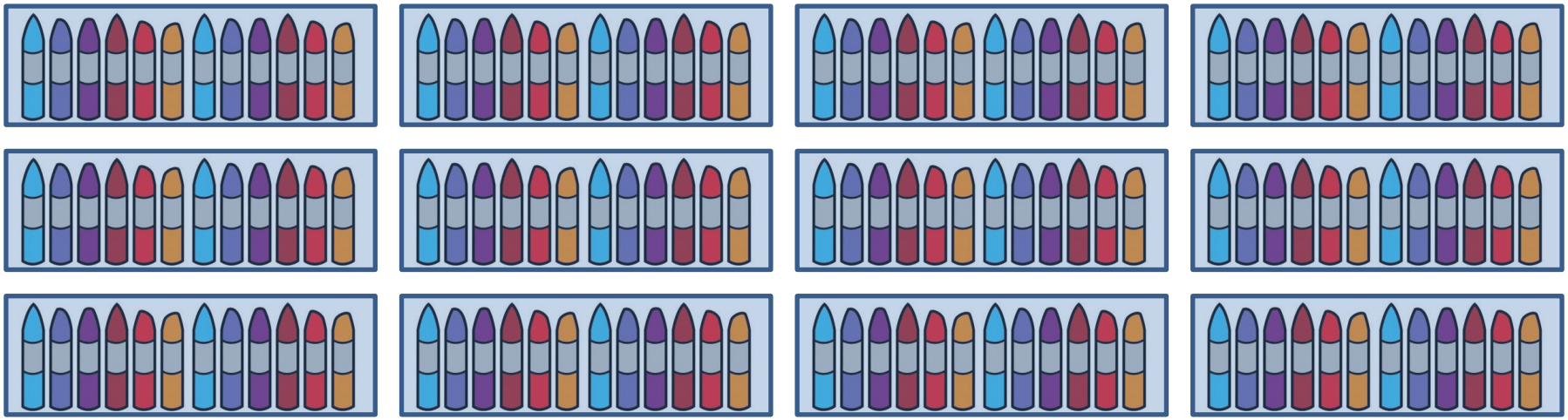

12 paquets de 10 craies

12 x 10

12 dizaines

= 120

Multiplier par dix
c’est comme lire
le nombre de dizaines
et trouver
le nombre qui correspond

exemples…

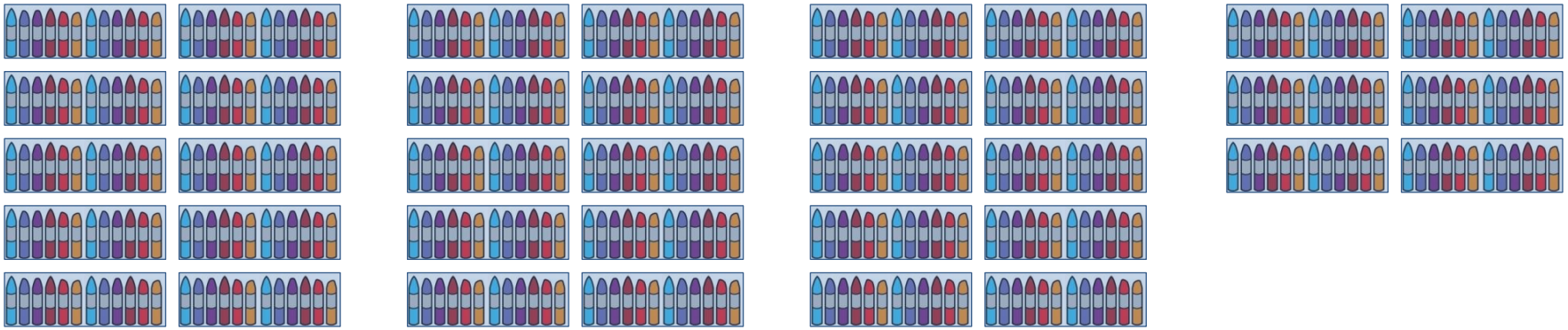

36 paquets de 10 craies

36 x 10

c’est 36 dizaines

= 360

donc 3 centaines et 6 dizaines

À toi de jouer !

Prends ton ardoise,
écris la multiplication
et trouve
le résultat

Pour chaque page, tu trouveras la correction sur la page d’après.

Pour t’aider :

……. paquets de 10 craies

……. x 10

……. dizaines

= ……. 0

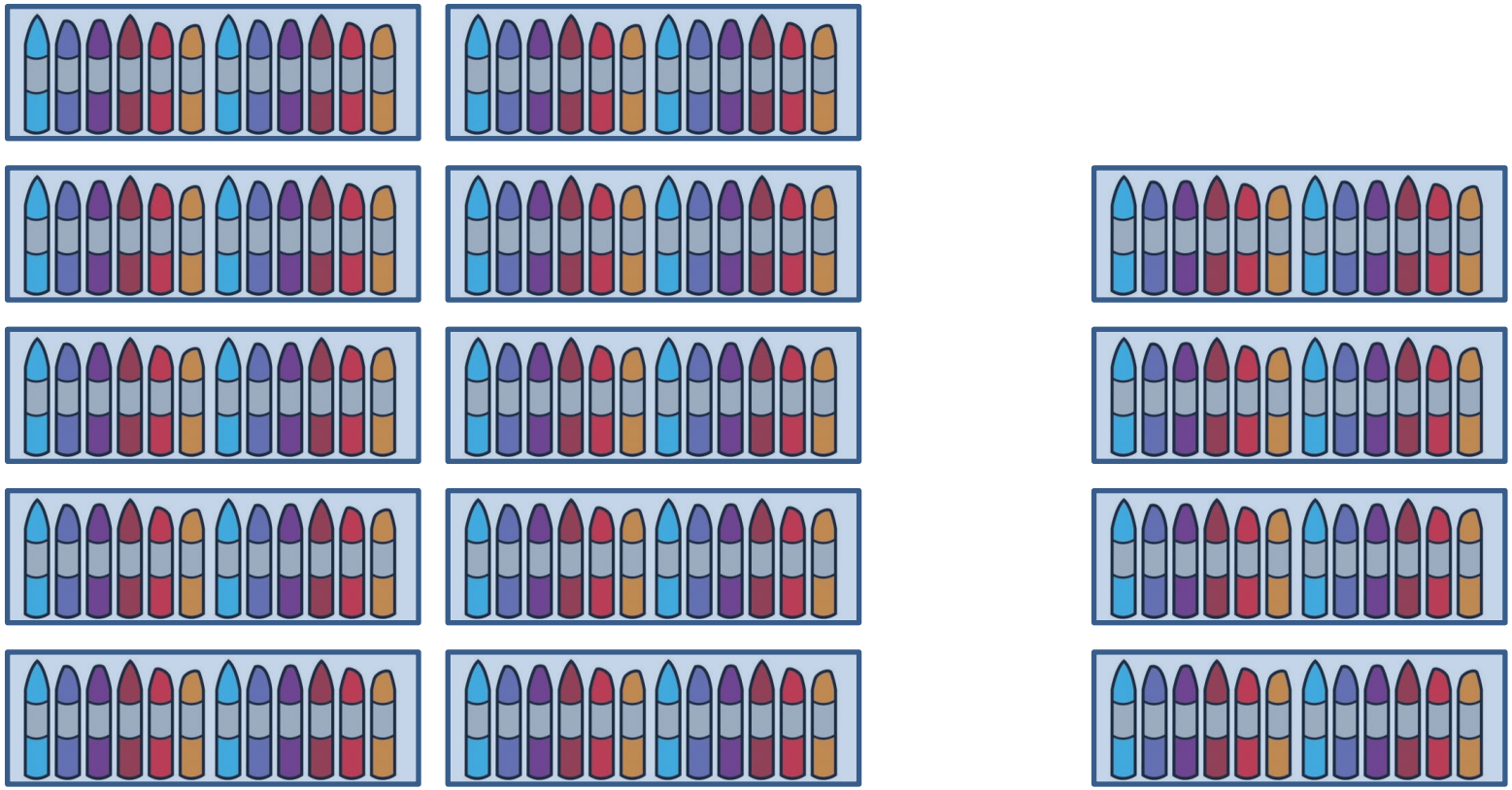

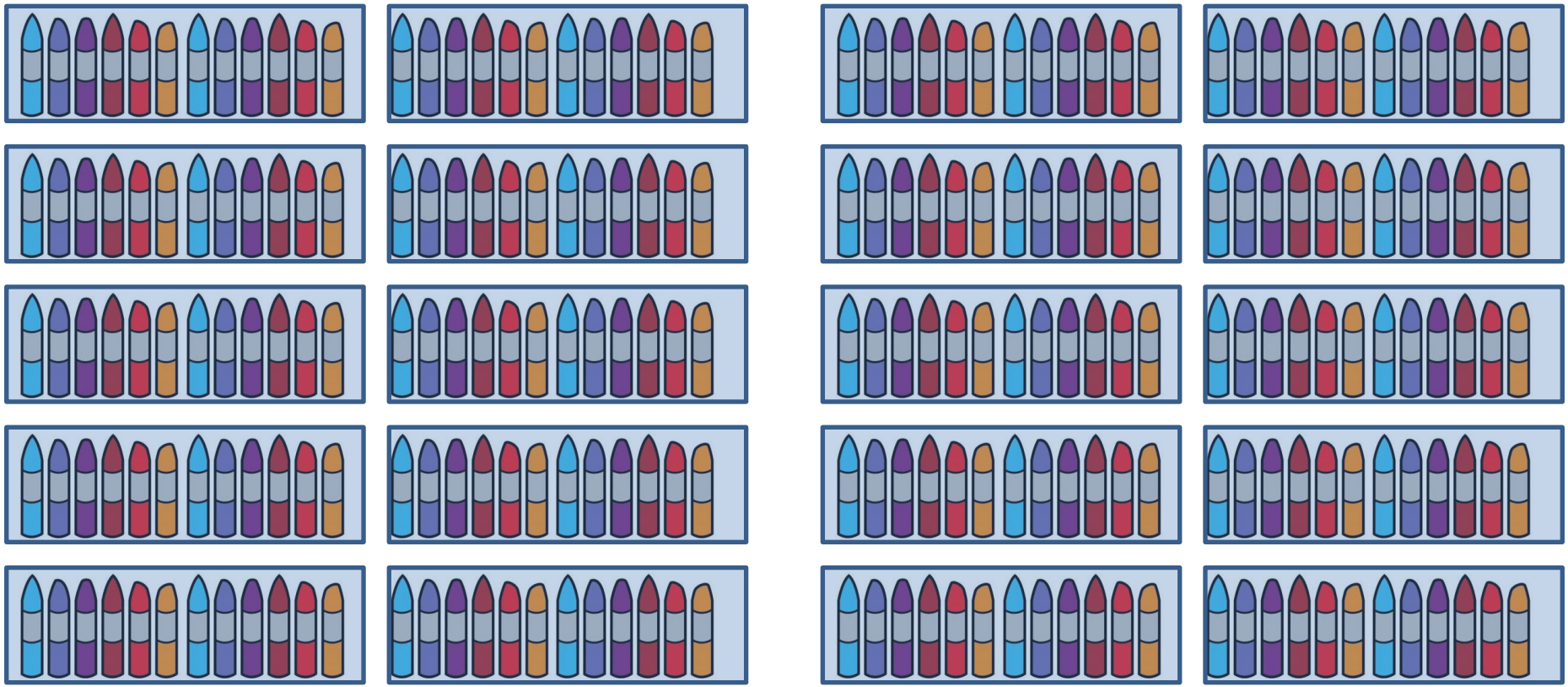

14 paquets de 10 craies

14 x 10

14 dizaines

= 140

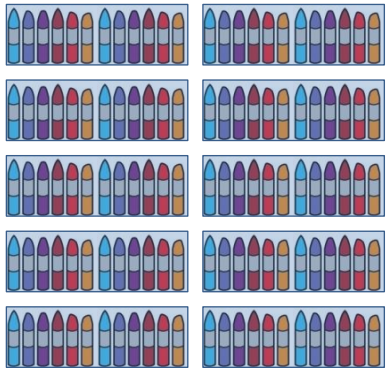

20 paquets de 10 craies

20 x 10

20 dizaines

= 200

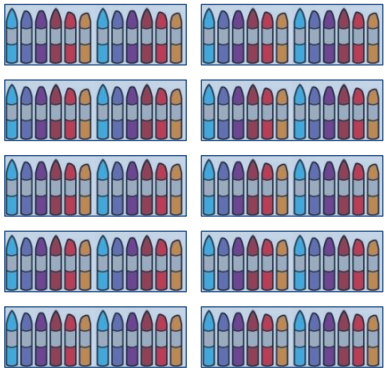

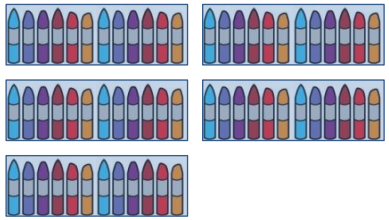

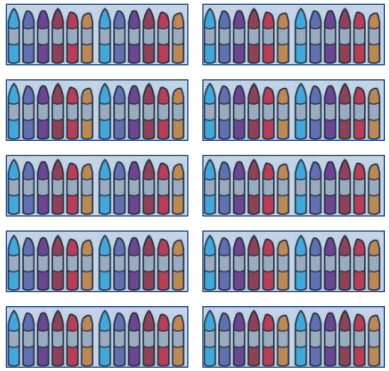

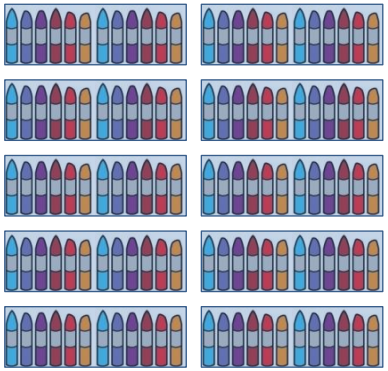

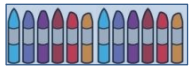

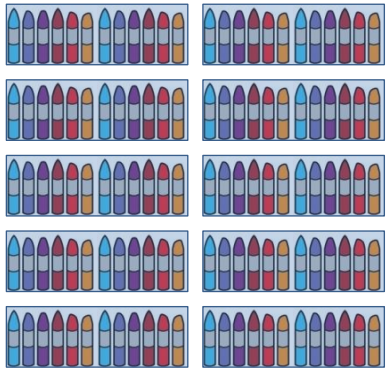

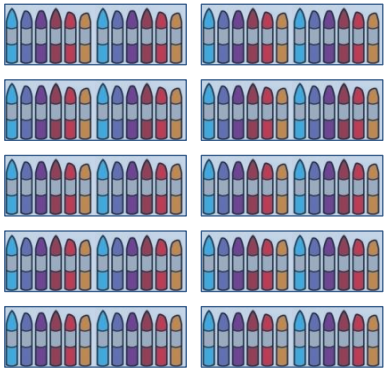

25 paquets de 10 craies

25 x 10

25 dizaines

= 250

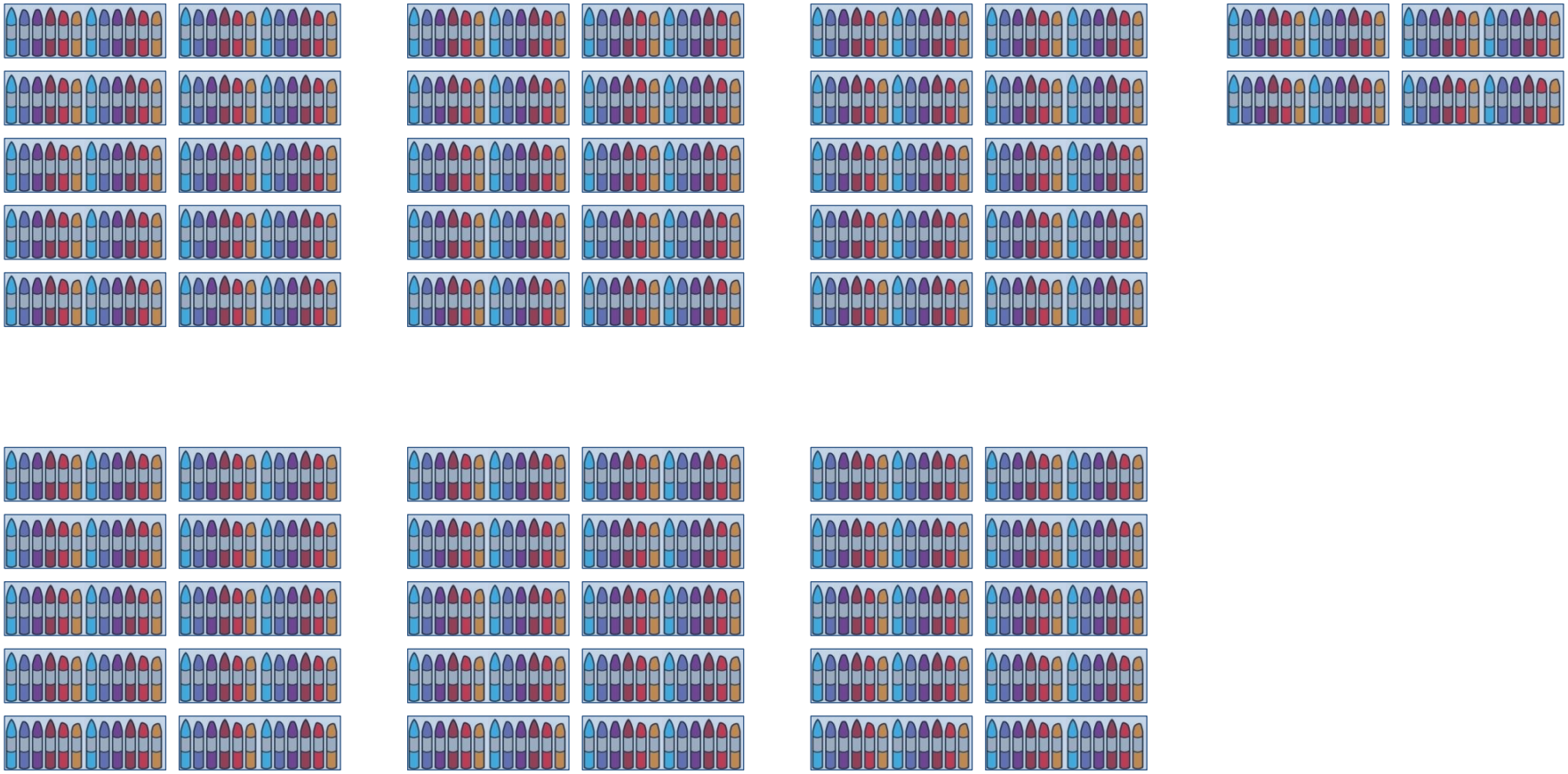

41 paquets de 10 craies

41 x 10

41 dizaines

= 410

64 paquets de 10 craies

64 x 10

64 dizaines

= 640